SUSKAIČIUOK DANTUKUS

Suskaičiuok ir įrašyk teisingą atsakymą į langelius.

I LYGIS- SUDĖTIS

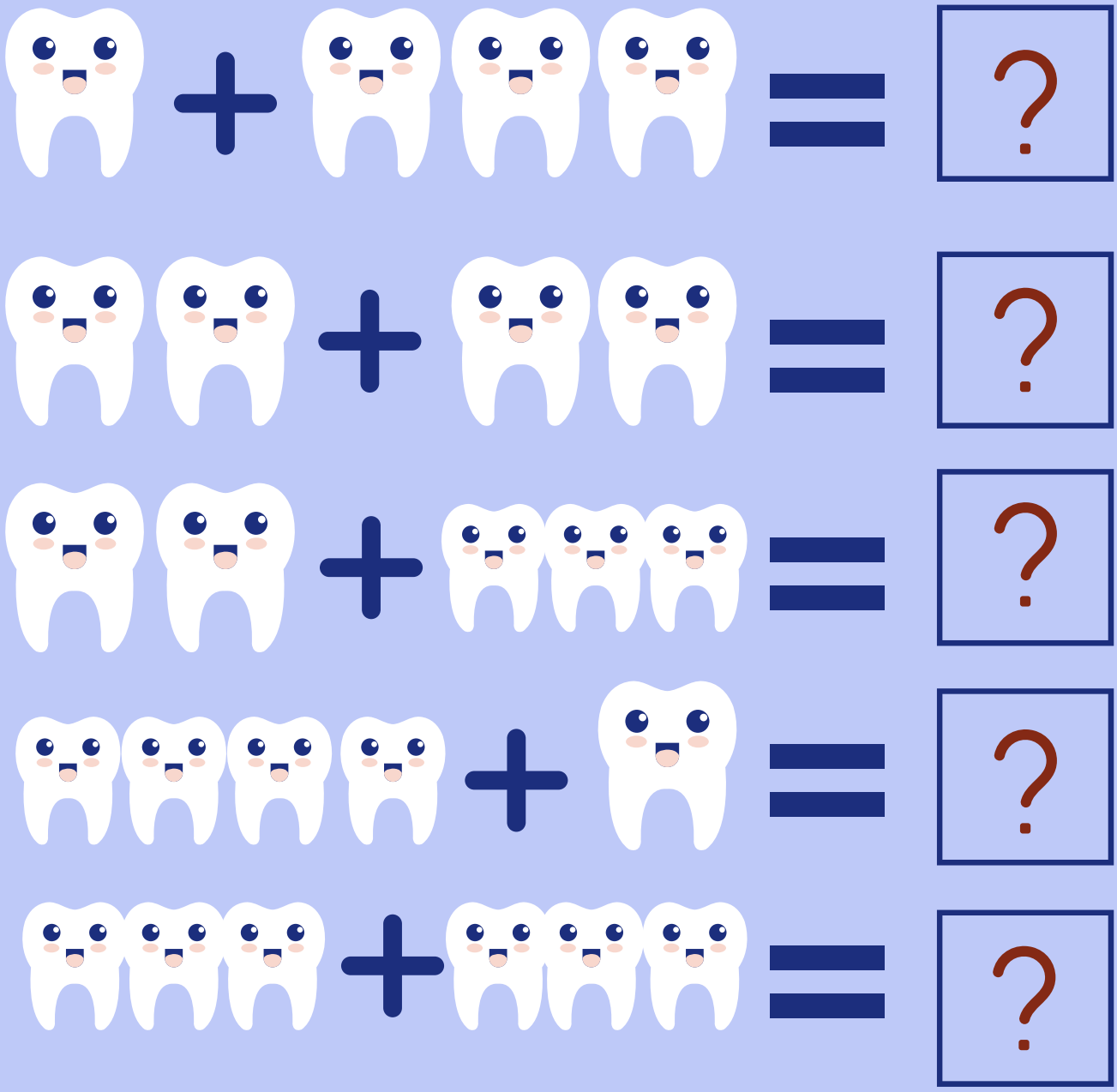

VILNIUS SVEIKIAU
GEROS SAVIJAUTOS BIURAS

II LYGIS- ATIMTIS

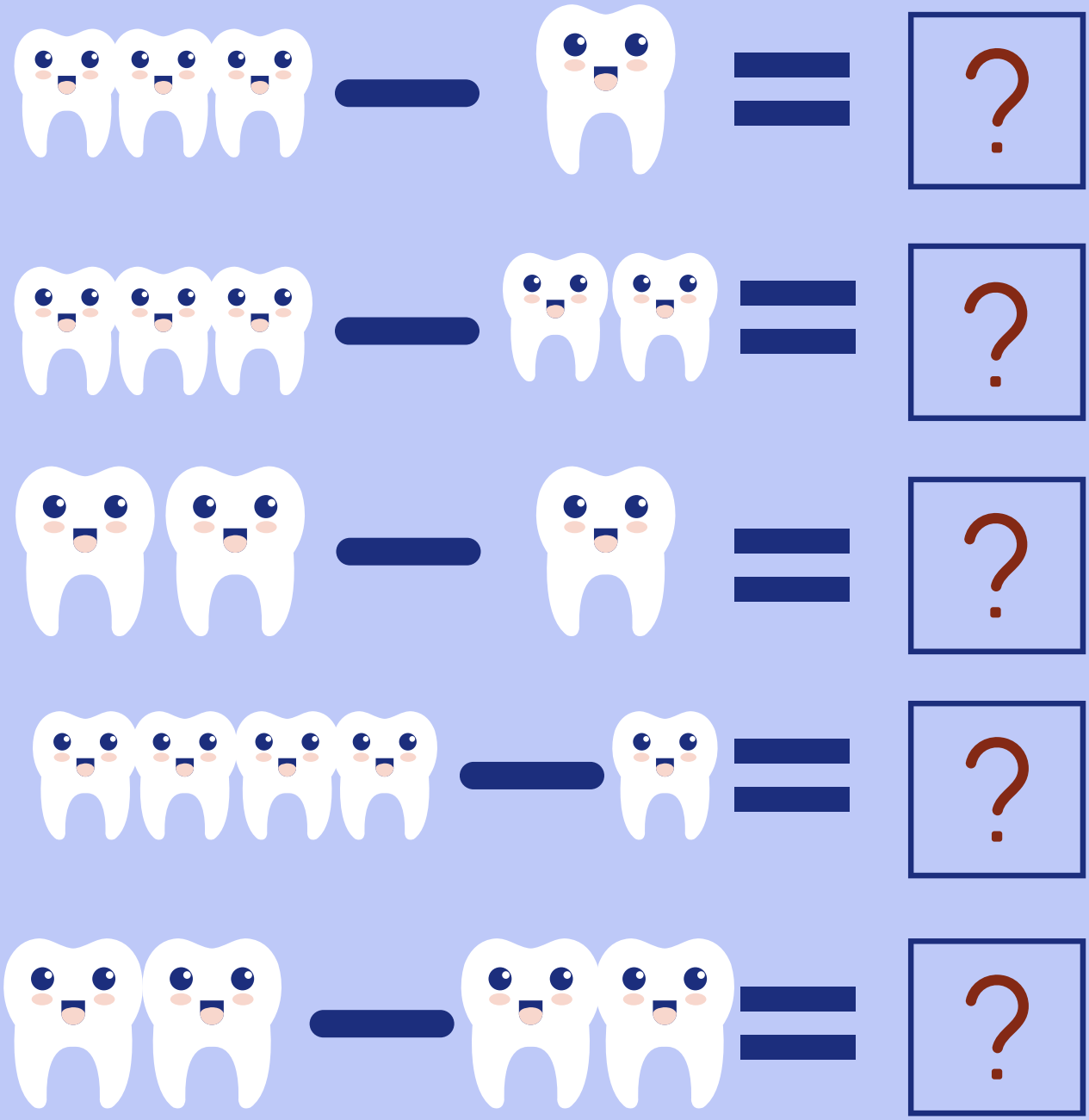

VILNIUS SVEIKIAU
GEROS SAVIJAUTOS BIURAS

III LYGIS- DAUGYBA

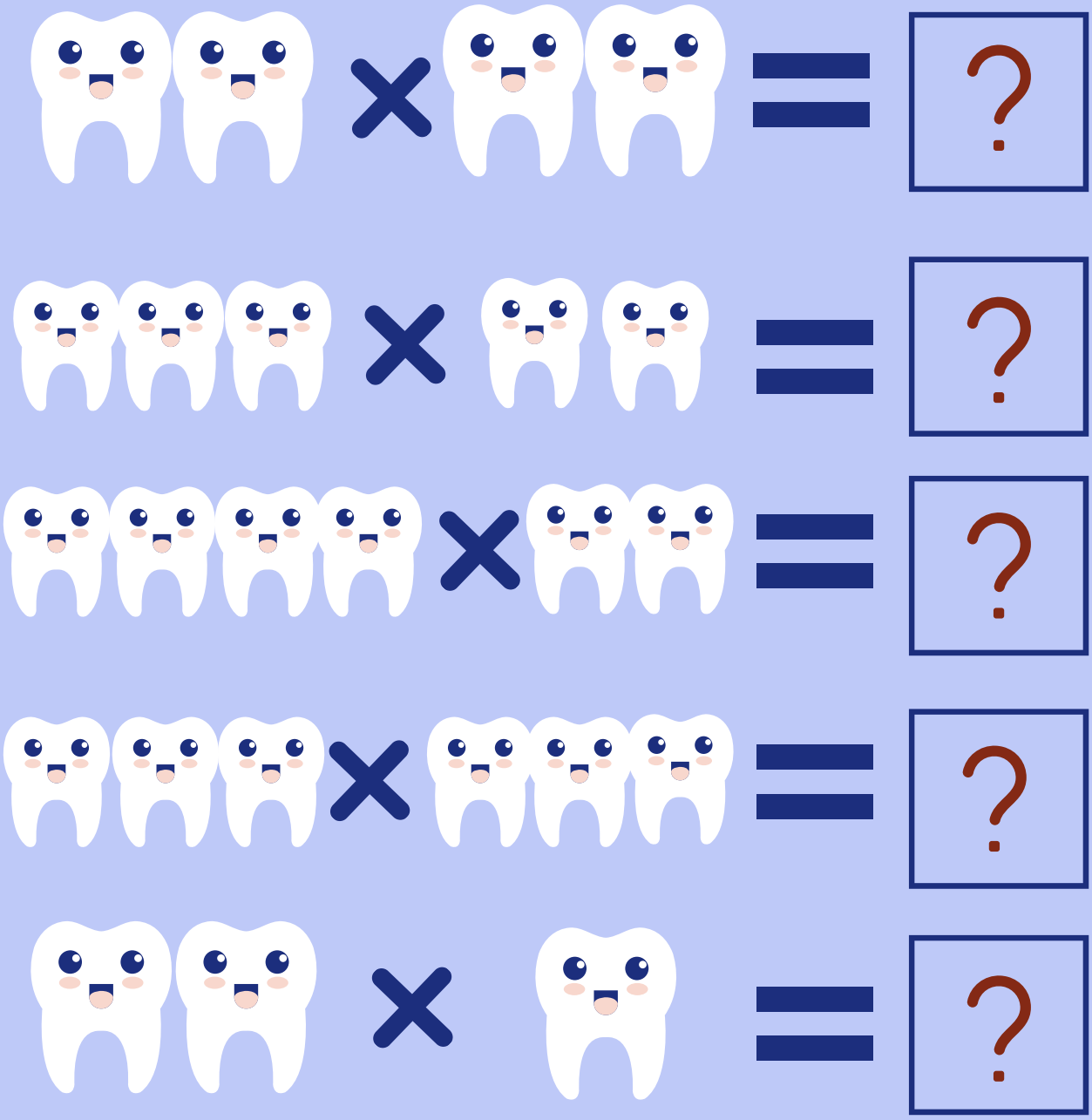

VILNIUS SVEIKIAU
GEROS SAVIJAUTOS BIURAS

IV LYGIS- DALYBA

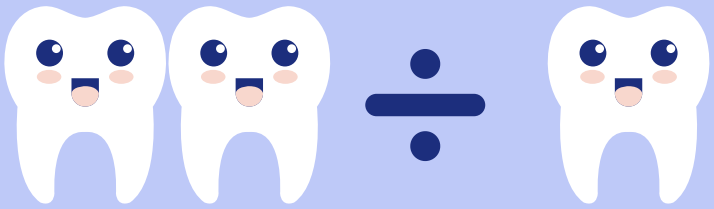

= ?

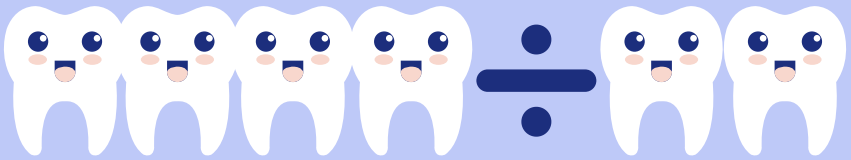

= ?

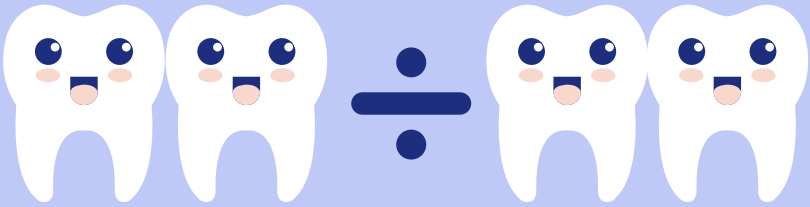

= ?

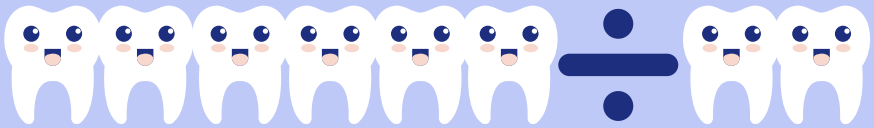

= ?

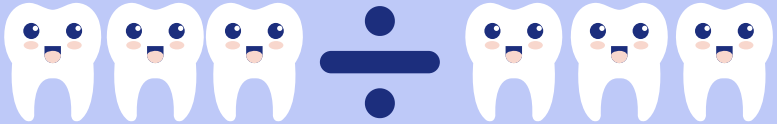

= ?